MERGULHANDO NA MATEMÁTICA

IDEIA CRIATIVA

MERGULHADOR

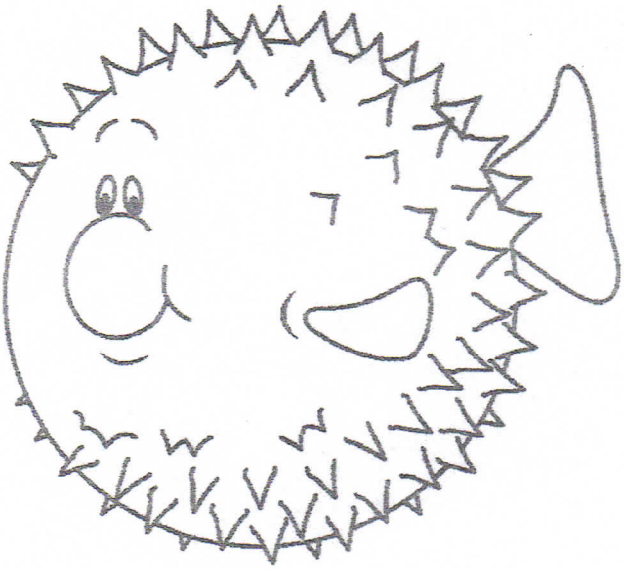

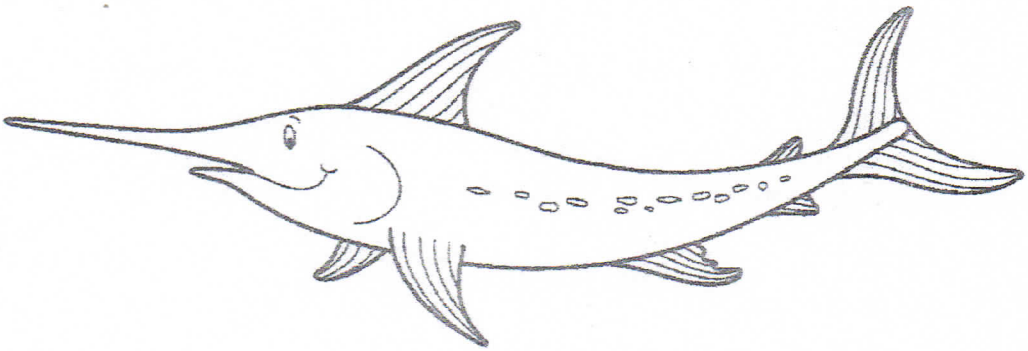

PINTE O PEIXE GORDO E FAÇA UM X NO PEIXE MAGRO.

MERGULHANDO NA MATEMÁTICA

IDEIA CRIATIVA

MERGULHADOR _____

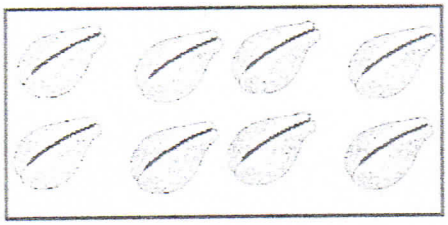

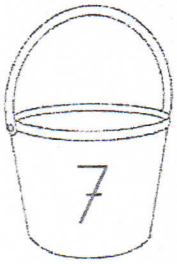

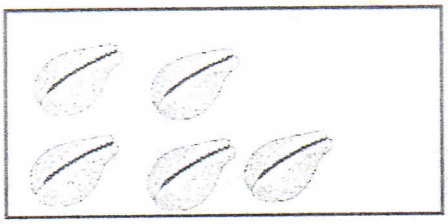

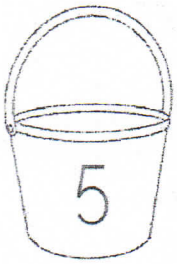

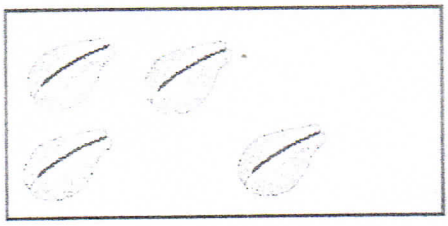

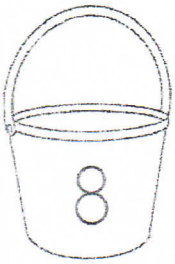

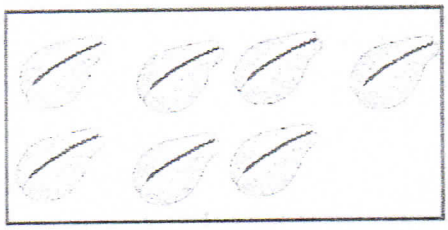

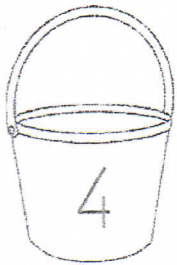

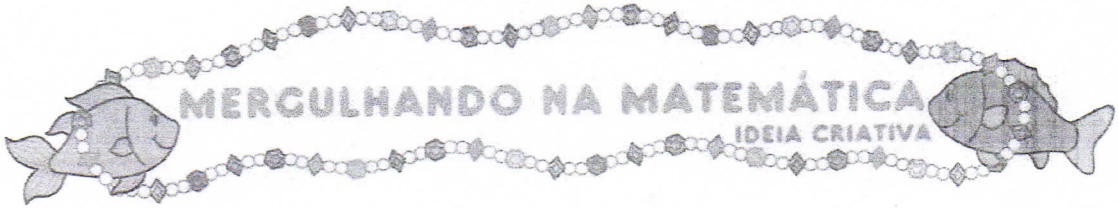

COLOQUE CADA GRUPO DE CONCHAS NO BALDE CORRETO

MERGULHADOR

VAMOS PESCAR?

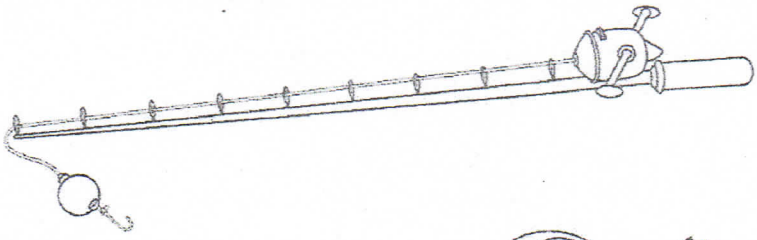

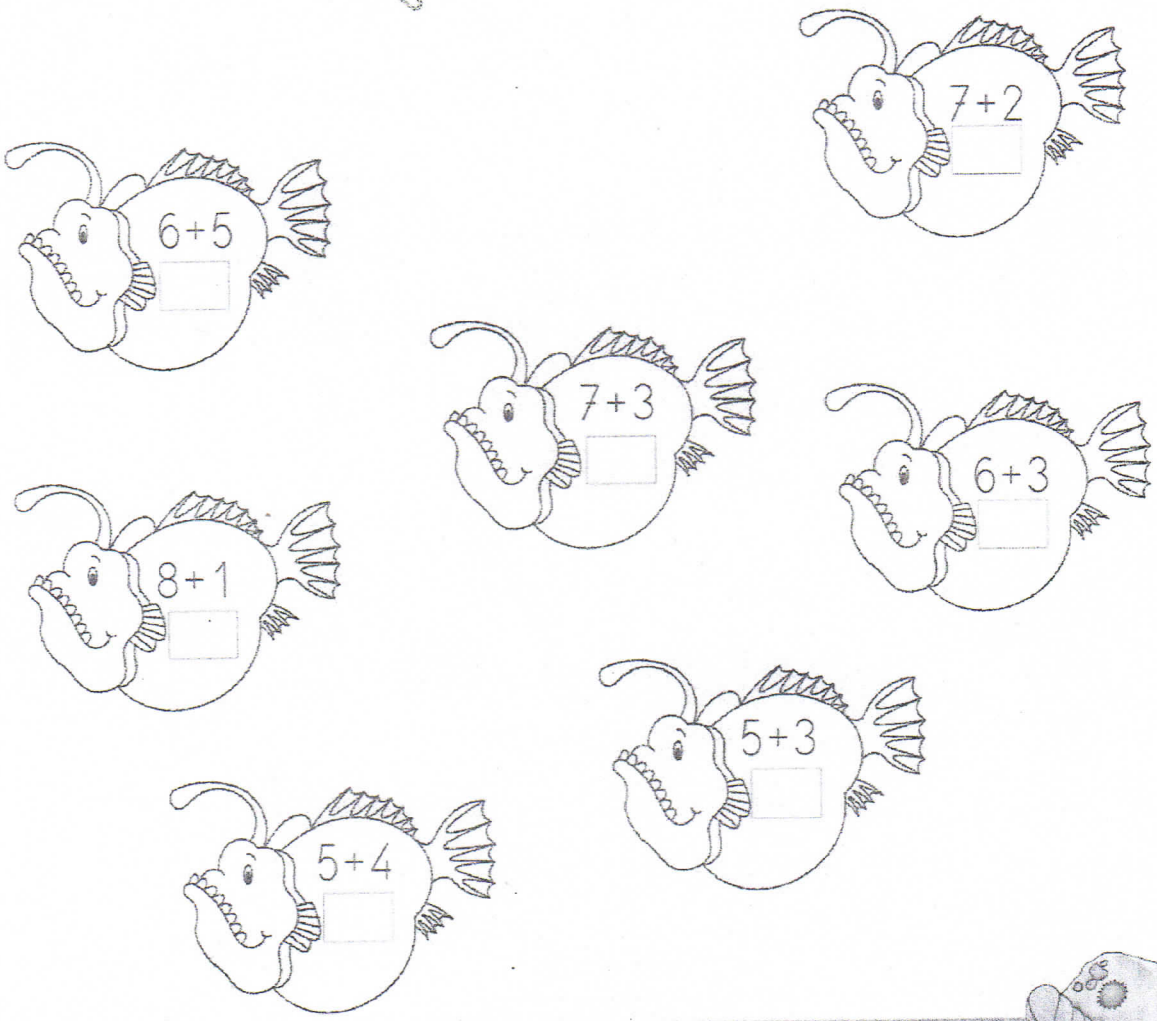

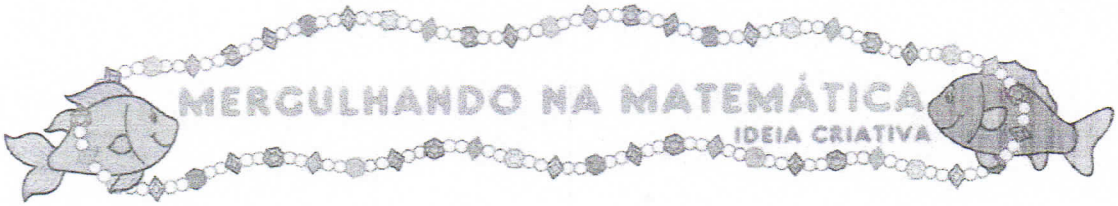

SOME E PESQUE APENAS OS PEIXES QUE TIVEREM SOMA IGUAL Á 9.

MERGULHADOR

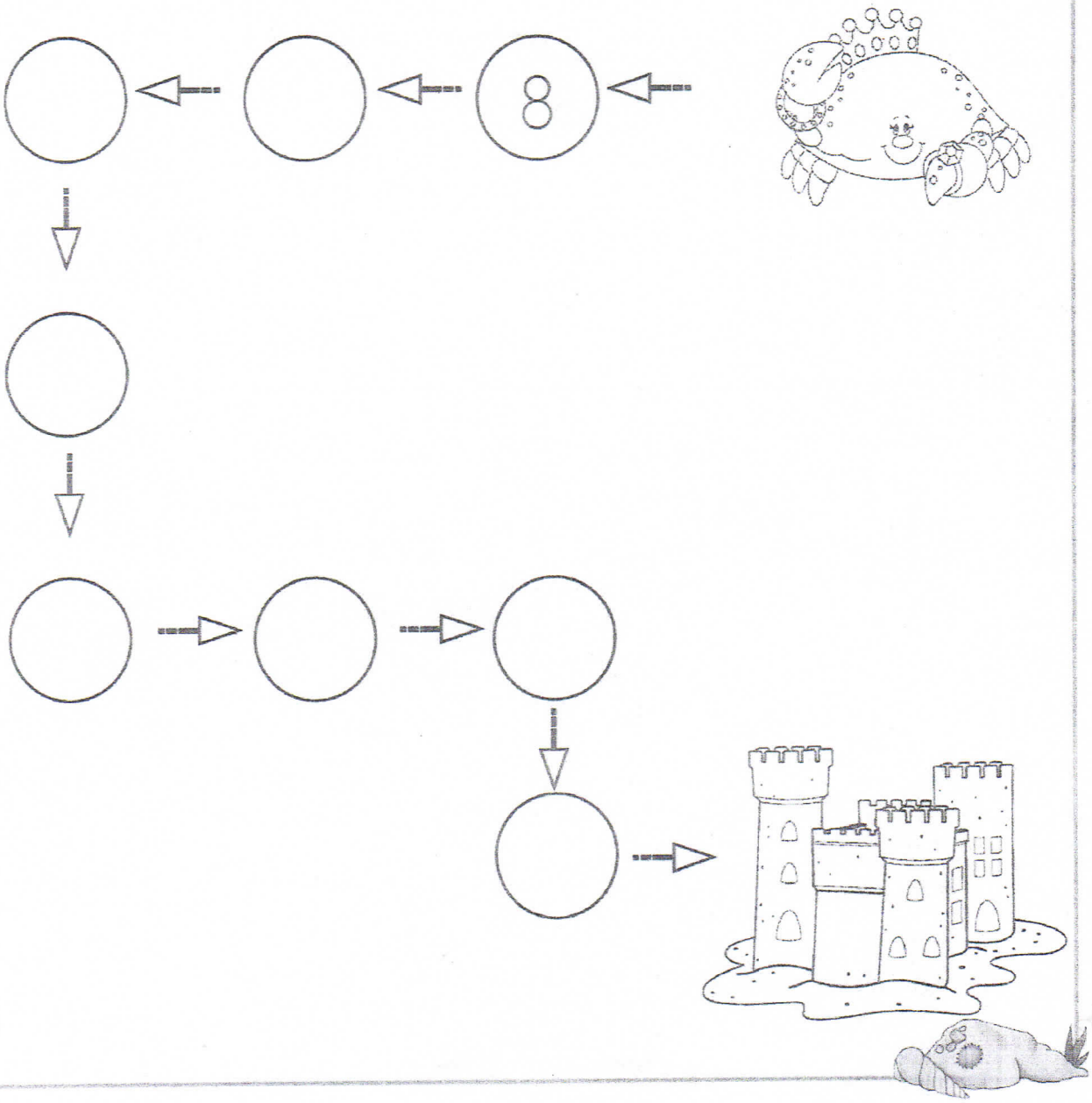

LEVE O REI SIRI ATÉ SEU CASTELO NA PRAIA SEGUINDO AS SETAS E COMPLETANDO EM ORDEM DECRESCENTE.

MERGULHANDO NA MATEMÁTICA

IDEIA CRIATIVA

MERGULHADOR _____

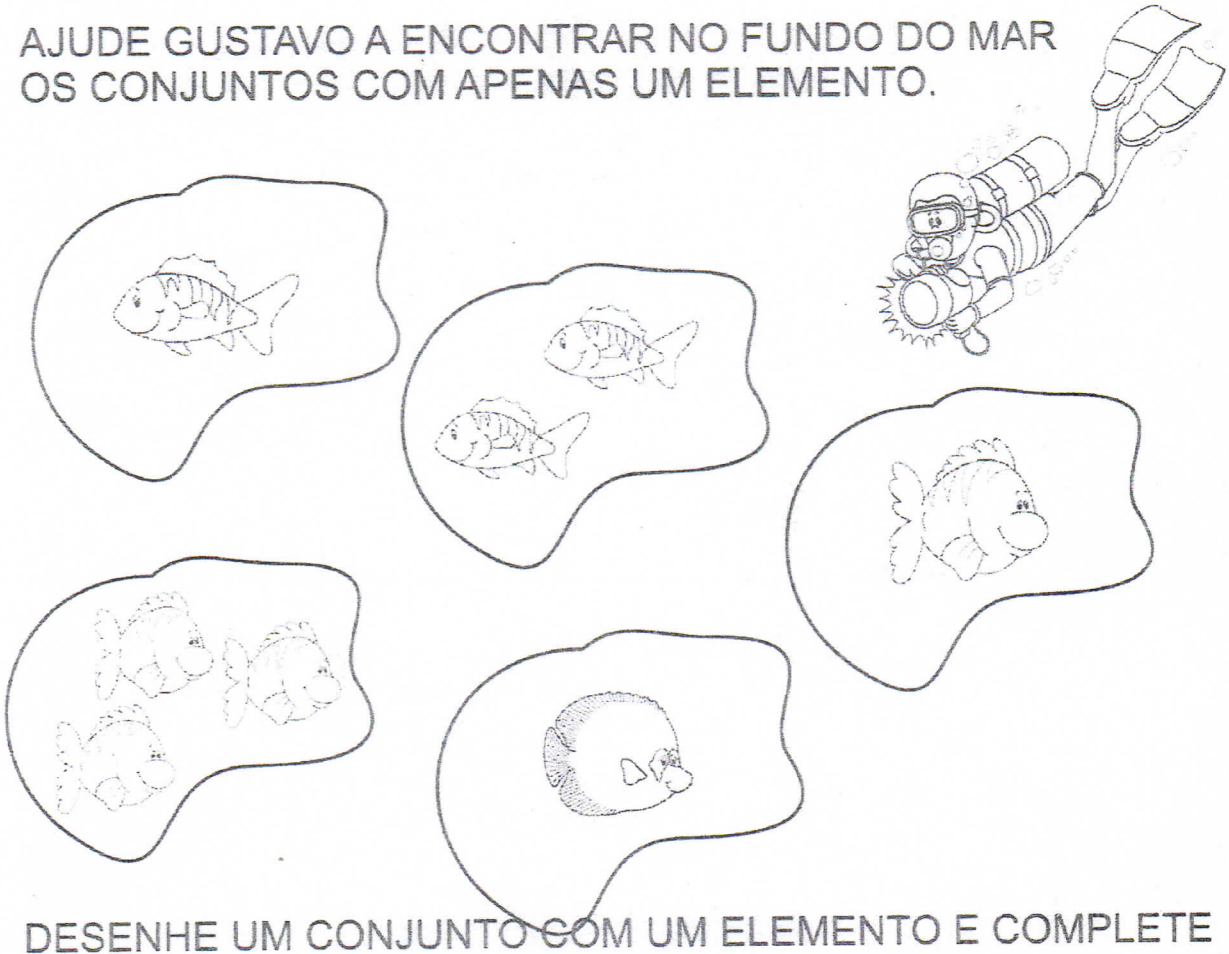

AJUDE GUSTAVO A ENCONTRAR NO FUNDO DO MAR OS CONJUNTOS COM APENAS UM ELEMENTO.

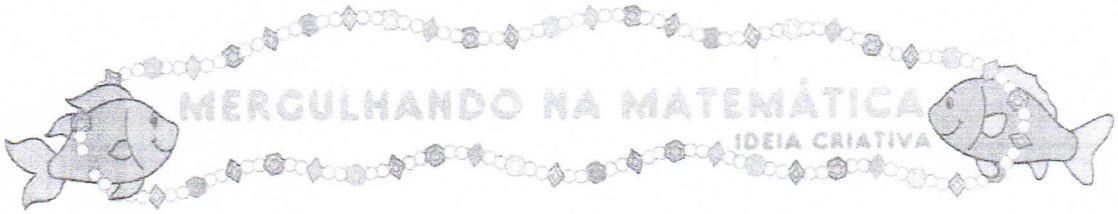

DESENHE UM CONJUNTO COM UM ELEMENTO E COMPLETE O QUADRO.

☐ ELEMENTO

☐ UNIDADE

MERGULHADOR

PINTE O PEIXE QUE TRÁS O RESULTADO DA CONTA.

2+2=

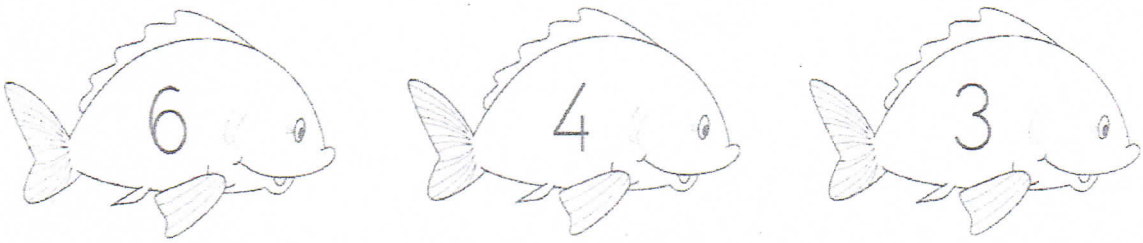

1+2=

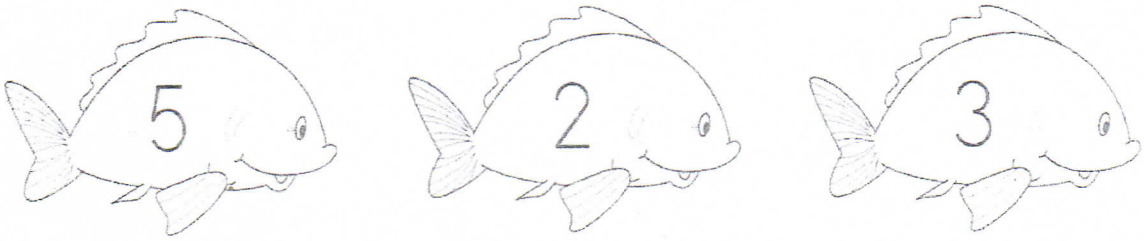

5+2=

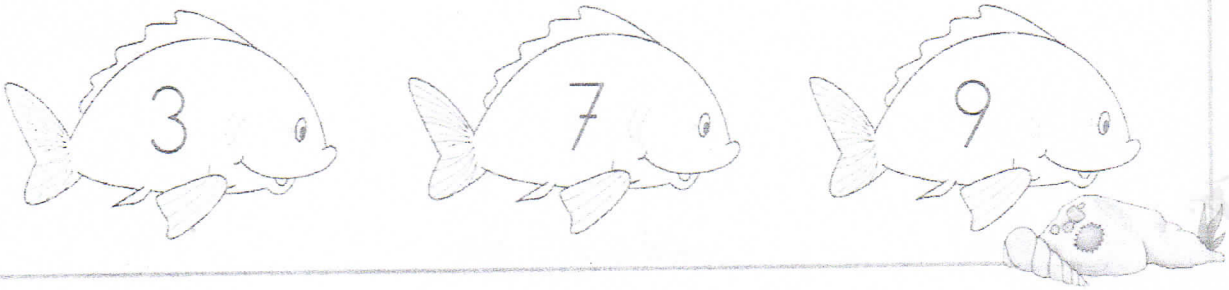

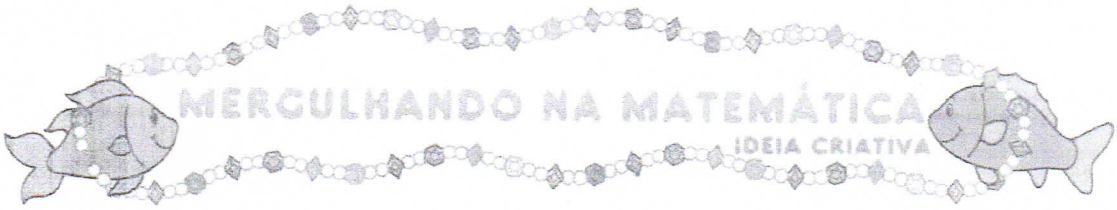

MERGULHADOR

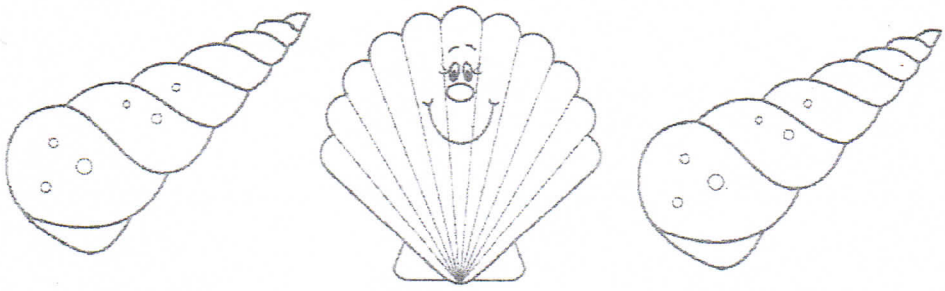

PINTE AS CONCHAS IGUAIS E CIRCULE A DIFERENTE.

DESENHE A QUANTIDADE INDICADA DE BOLINHAS EM CADA ESTRELA DO MAR.

5 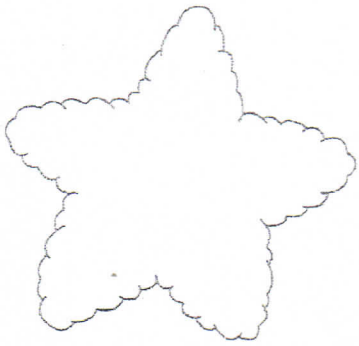

7 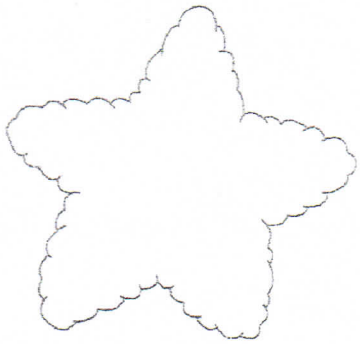

8 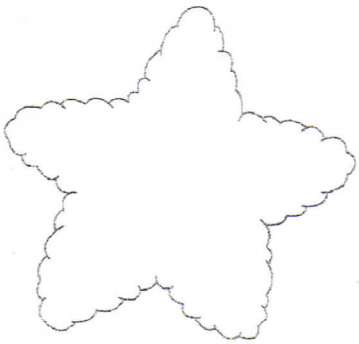

9 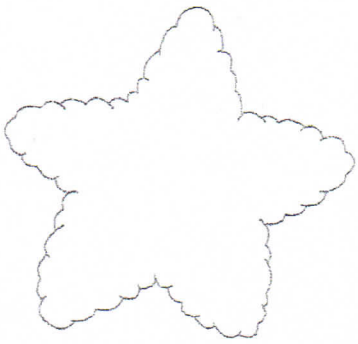

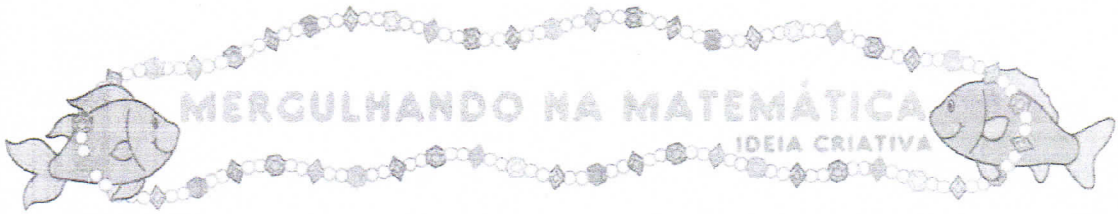

MERGULHADOR

PINTE UMA DEZENA DE PEIXINHOS NO CARDUME.

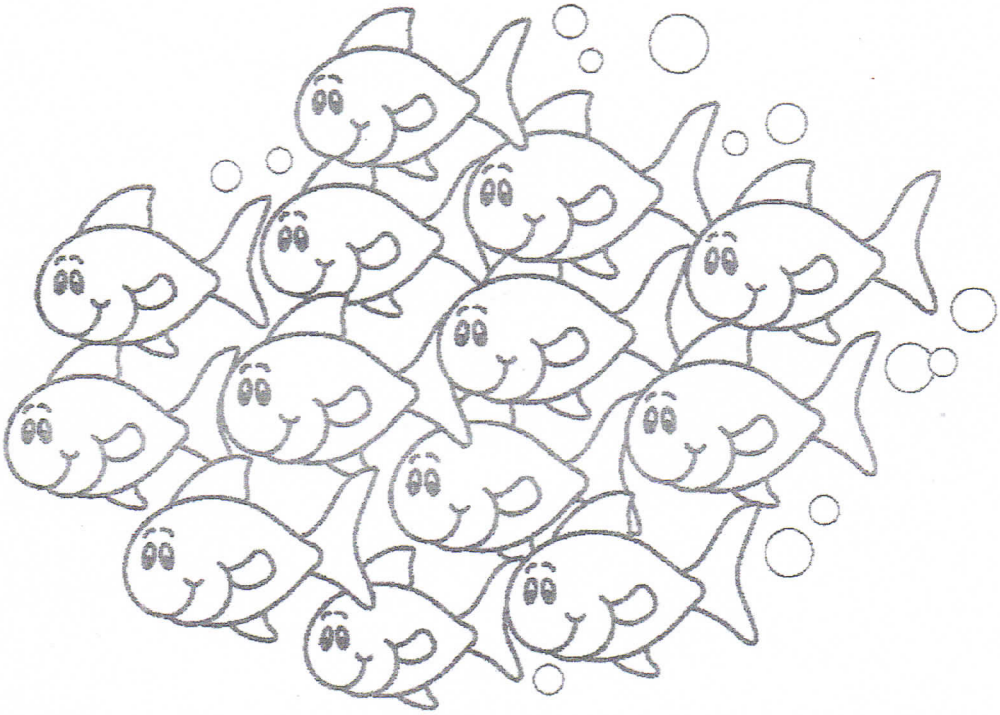

CONTINUE DESENHANDO ATÉ FORMAR UMA DEZENA.

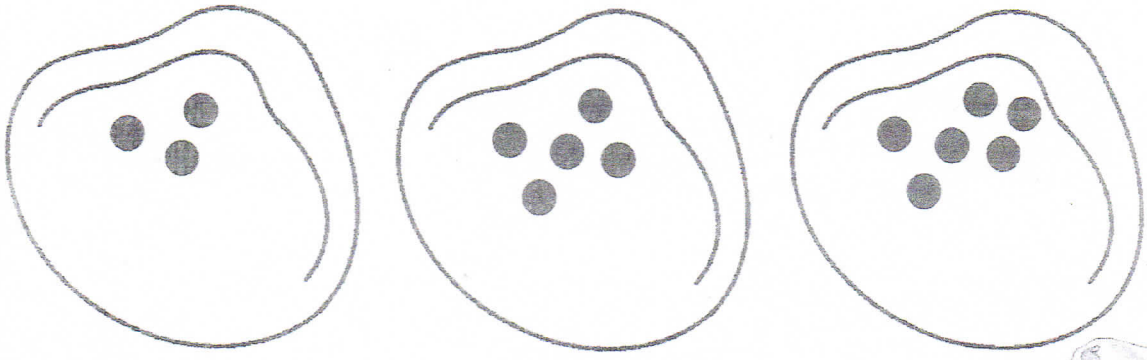

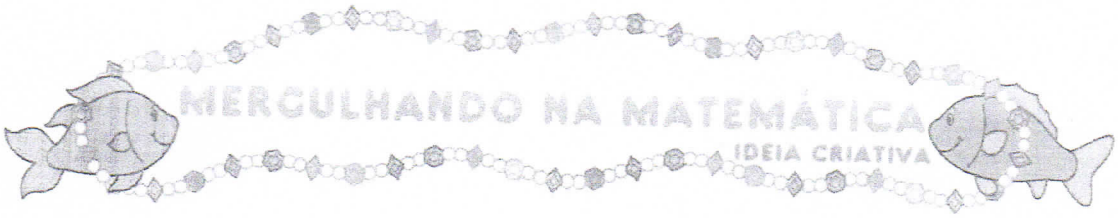

MERGULHADOR

QUAL FIGURA NÃO SE REPETE?

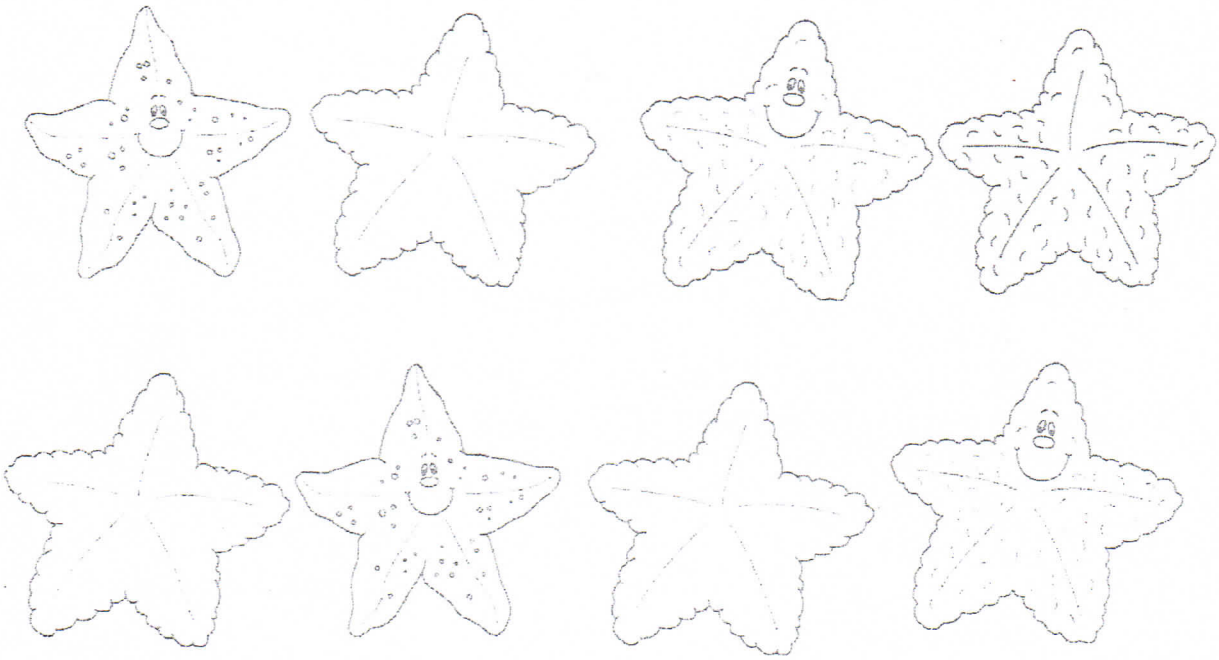

NUMERE, LIGUE OS PONTOS E FORME UMA LINDA ESTRELA.

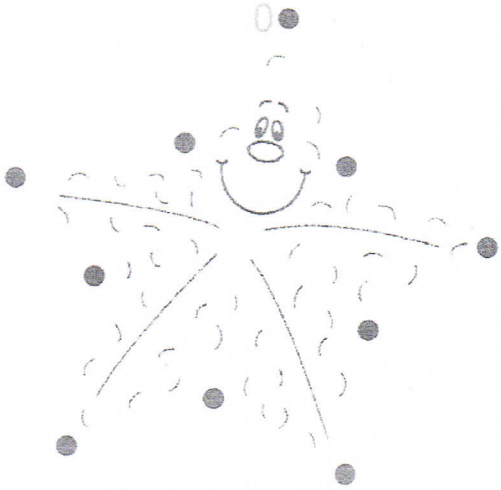

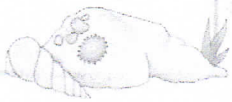

MERGULHANDO NA MATEMÁTICA

IDEIA CRIATIVA

MERGULHADOR

QUANTOS SÃO OS TENTÁCULOS DO POLVO?

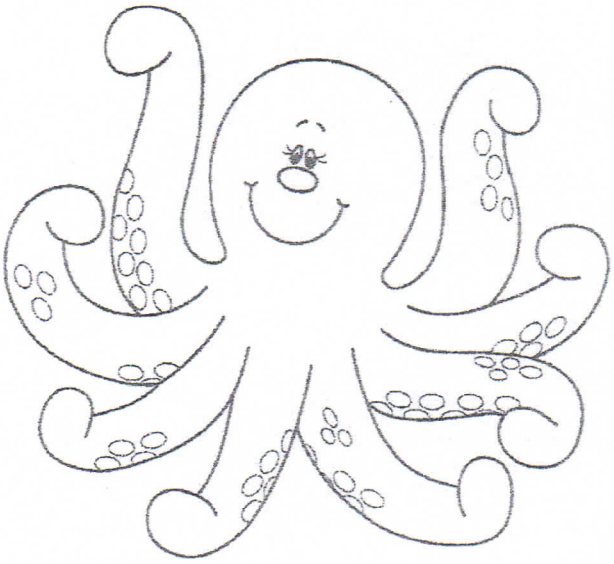

PINTE 8 ELEMENTOS EM CADA CONJUNTO.

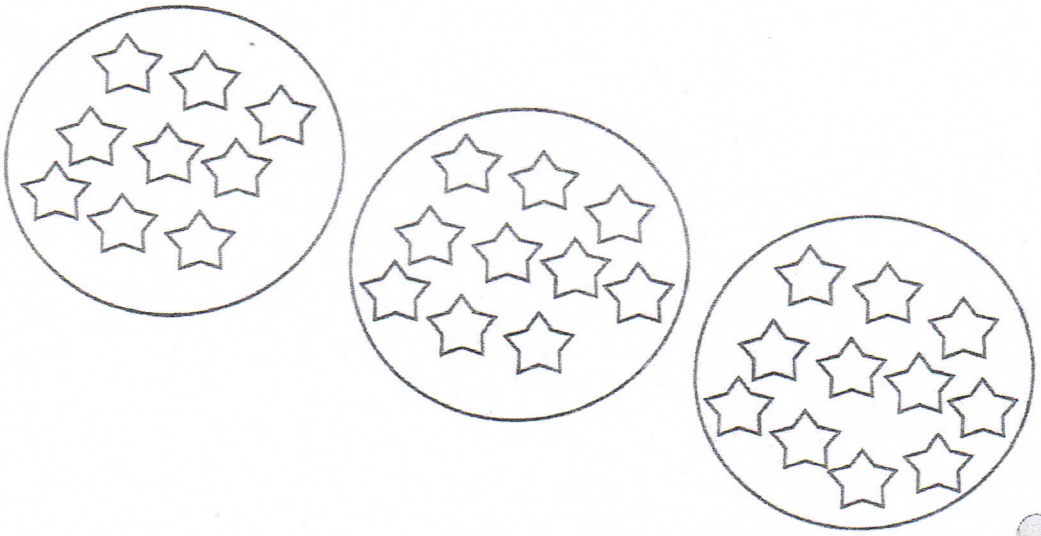